Name:_____ Class:_____ Date: _____

COVERS TOPICS TAUGHT IN GRADE R

38

Section A: Matching and Sorting (4 × 1 mark)

1.

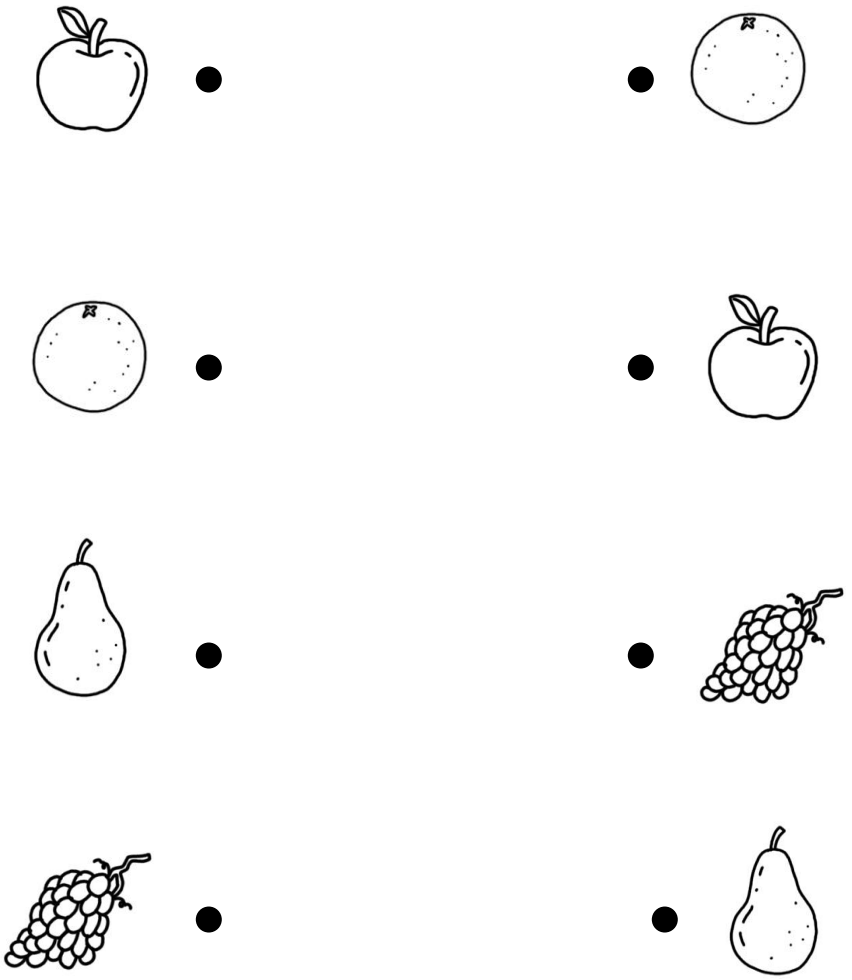

Match.

2.

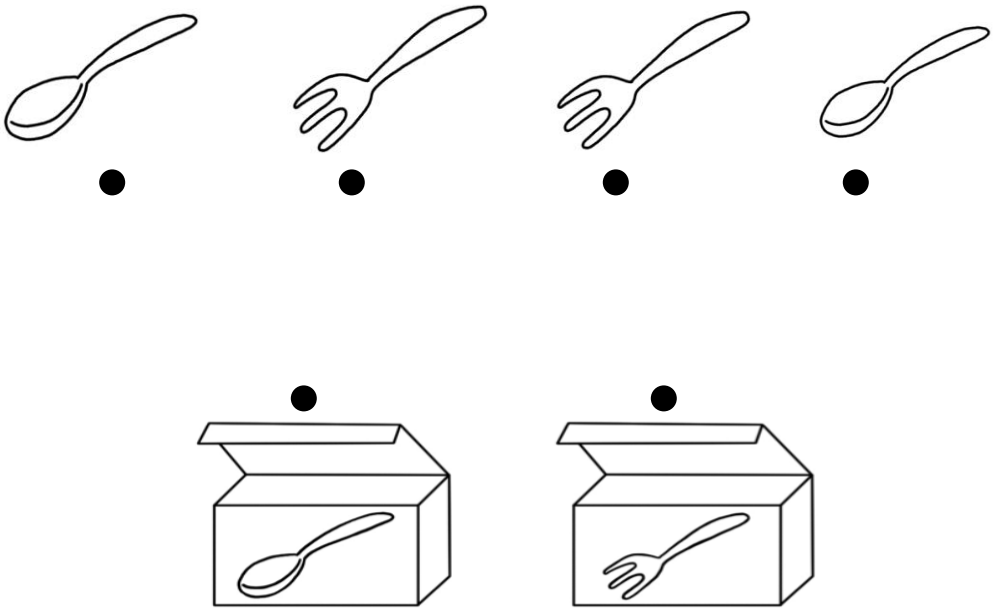

Match.

3.

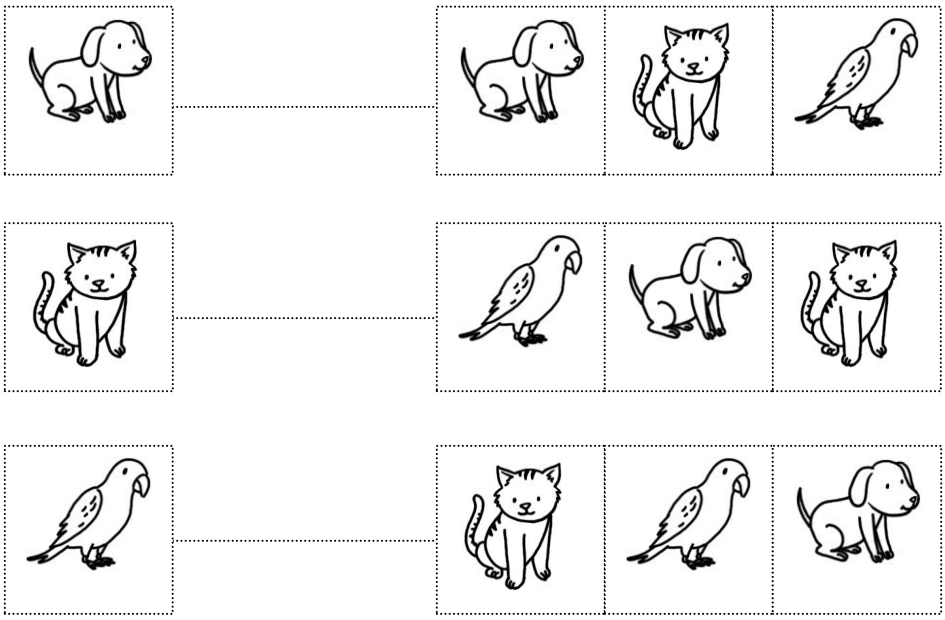

Circle the same animal in each row.

4.

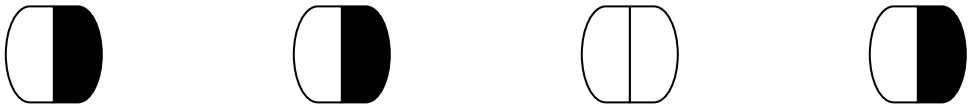

Cross out (8) the button that is not the same.

Section B: Order and Pattern (3 × 2 marks)

5. Look at the number lines.

(a) What number comes **before** 5? Circle.

1	2	3	4	5	6	7	8	9	10

(b) What number comes **after** 8? Circle.

1	2	3	4	5	6	7	8	9	10

6.

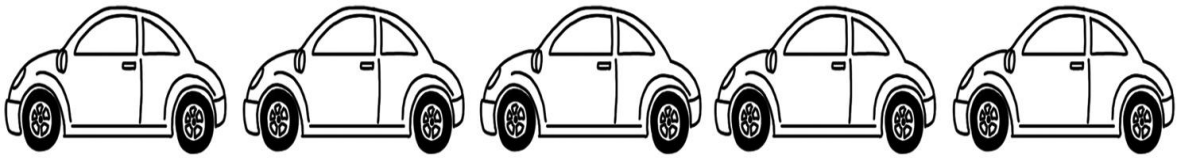

Colour the third car red.
Colour the fifth car yellow.

7. Draw the missing shape.

(a)

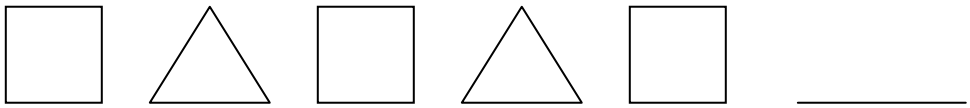

(b)

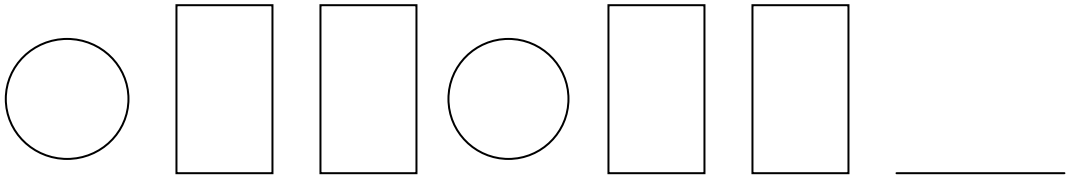

Section C: Counting and Number Value (6 × 2 marks)

8.

(a)

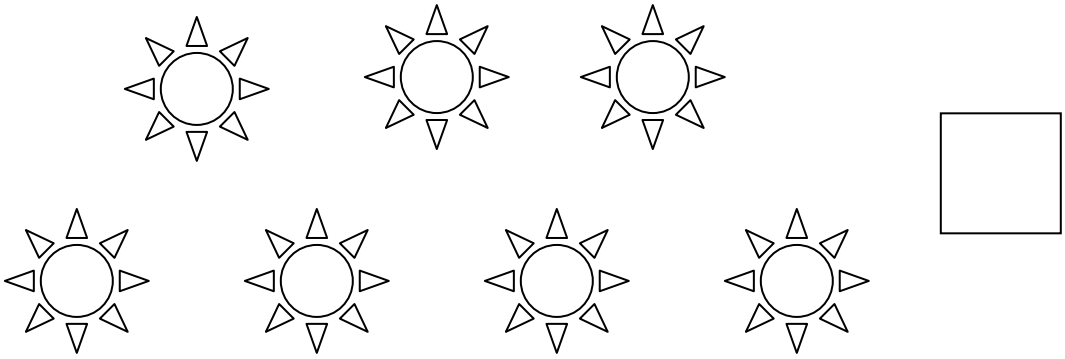

How many suns are there? Write.

(b) How many pencils are there? Write.

0 0 0 0 0 0 0 0
0 0 0 0 0 0
0 0

9.

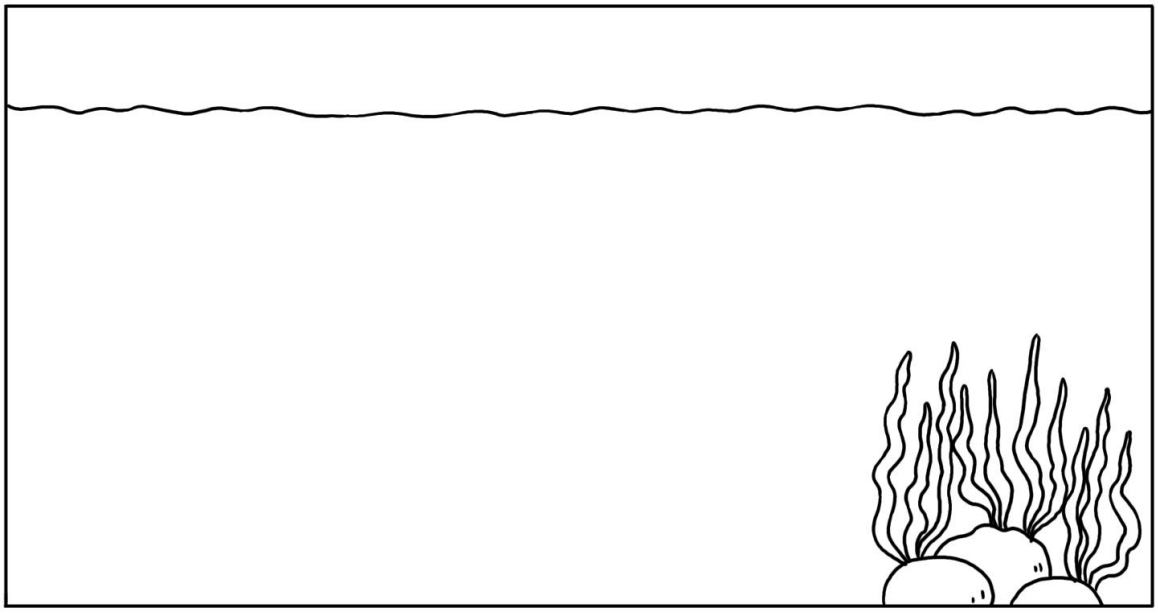

Draw six fish in the tank.

10.

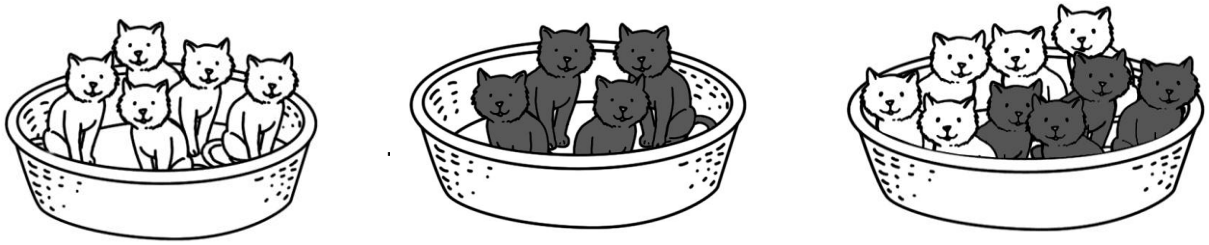

How many cats are there altogether? Count and write.

+ =

11.

(a)

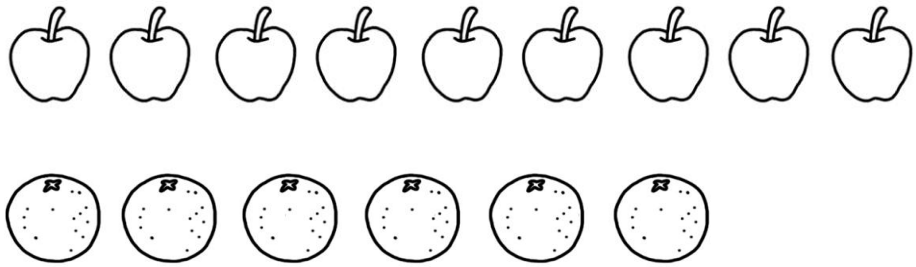

Are there more apples or oranges? Tick (3).

(b)

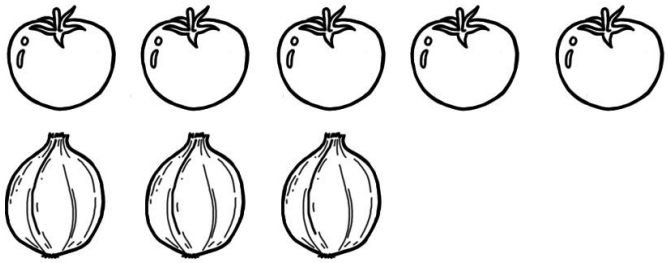

Are there fewer tomatoes or onions? Tick (3).

12.

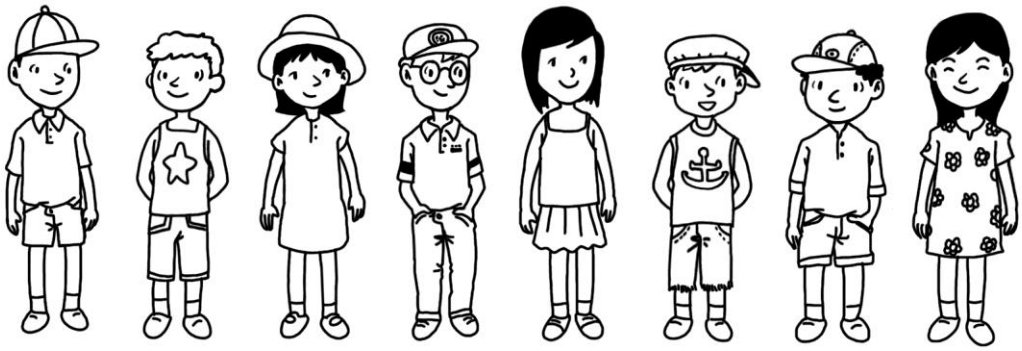

How many children are **not** wearing hats? Count and write.

children are not wearing hats.

13. Look at the number line.

1	2	3	4	5	6	7	8	9	10

(a) Cross out (8) the numbers that are less than 3.

(b) Circle the numbers that are more than 7.

(c) Colour the number that is one more than 6 red.

(d) Colour the number that is one less than 5 blue.

Section D: Size and Shape (8 × 2 marks)

14.

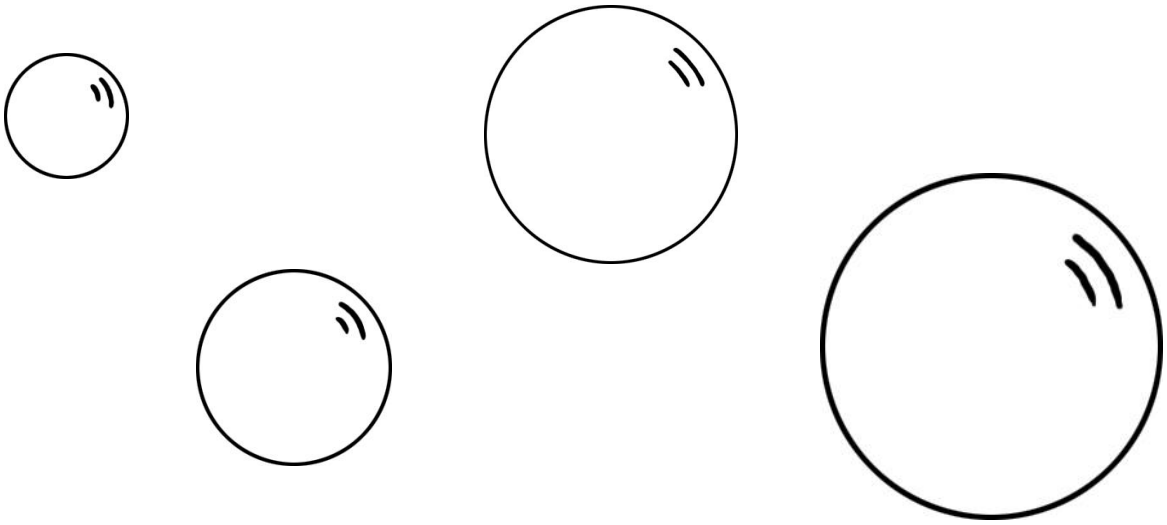

Cross out (8) the biggest ball.
Circle the smallest ball.

15.

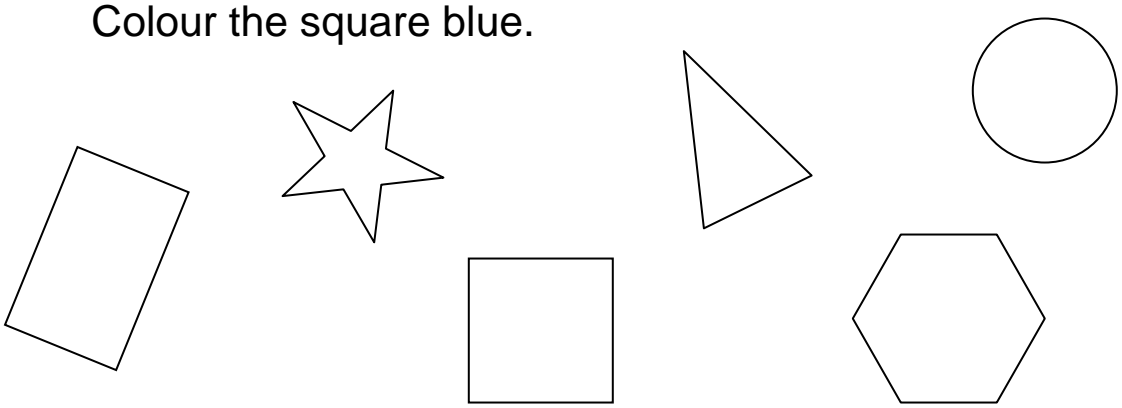

Colour the circle green.
Colour the triangle red.
Colour the square blue.

16. Draw a triangle on top of a square.

17. Draw a circle inside a square.

18. Draw a house using a rectangle, a square and a triangle.

19.

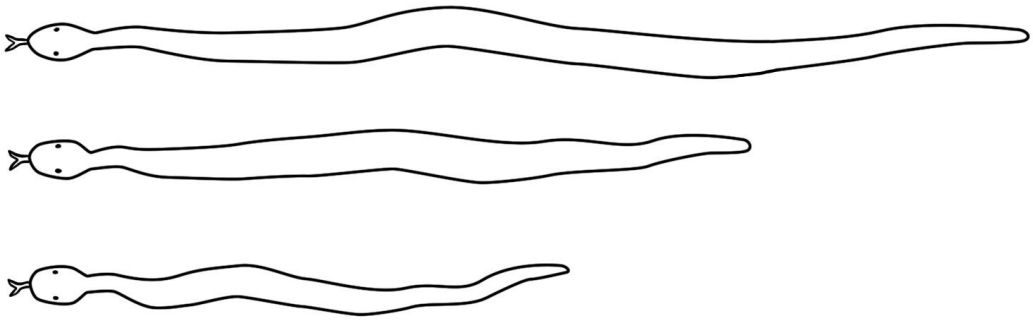

Colour the longest snake green.
Colour the shortest snake red.

20.

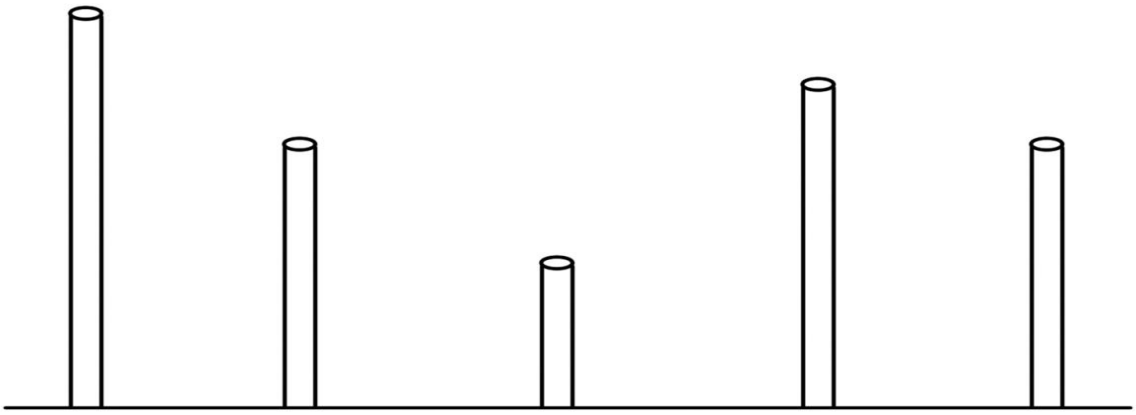

Circle the sticks that have the same length.

21.

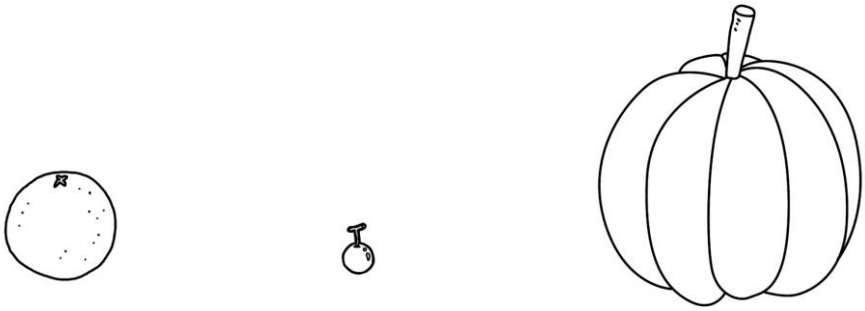

Circle the lightest fruit. Cross out (8) the heaviest fruit.

- End of Test -